29. 06. 2020

Draw accurately

1 How long is each line?

a)

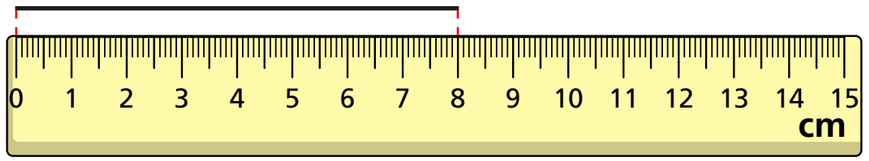

8 cm

b)

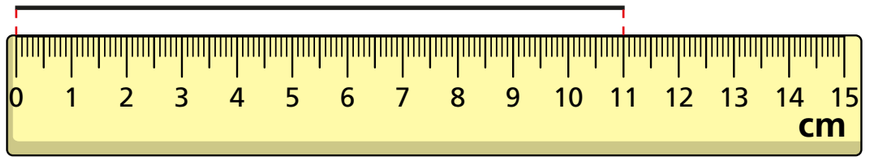

11 cm

c)

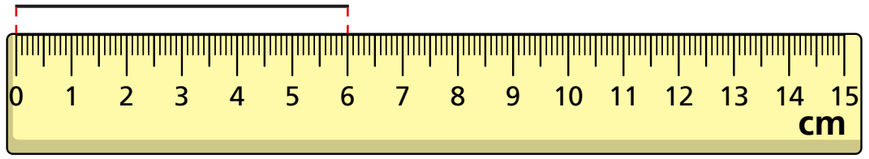

6 cm

2 Draw two lines that are each 5 cm long.

3

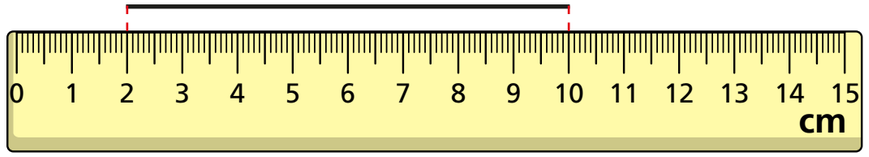

Dani says the line is 10 cm long.

a) What mistake has Dani made?

She hasn't started measuring from 0

b) How long is the line? 8 cm

4 What is the length of each line in millimetres?

a)

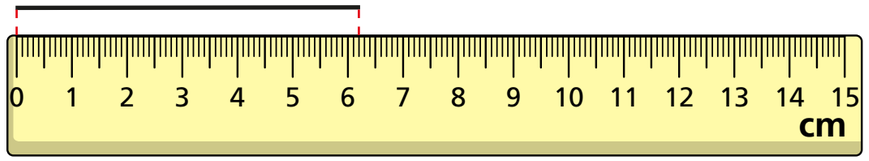

62 mm

b)

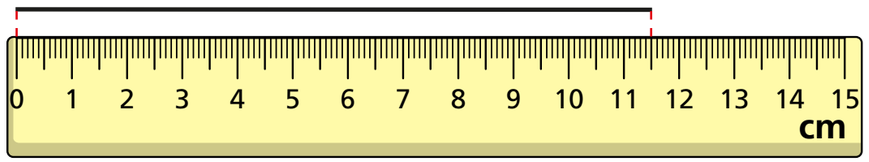

115 mm

c) _____

mm

© White Rose Maths 2020

5 Use a ruler to draw the lines.

a) Draw a line 8 cm long.

b) Draw a line 80 mm long.

What do you notice about the lines you have drawn?

Why is this?

They are the same length because 8 cm = 80 mm

6 Use a ruler to help you answer the questions.

a) Draw a 4 cm by 4 cm square.

b) Measure the length of the diagonal.

Give your answer in millimetres.

57 mm

7 Draw a rectangle 8 cm long and 32 mm wide.

8

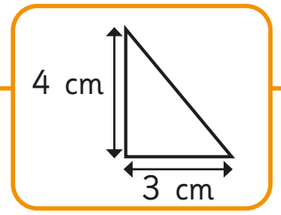

a) Make a sketch of the triangle.

b) Use your drawing to work out the perimeter of the triangle.

12 cm

© White Rose Maths 2020

30. 06. 2020

Recognise and describe 2D shapes

1

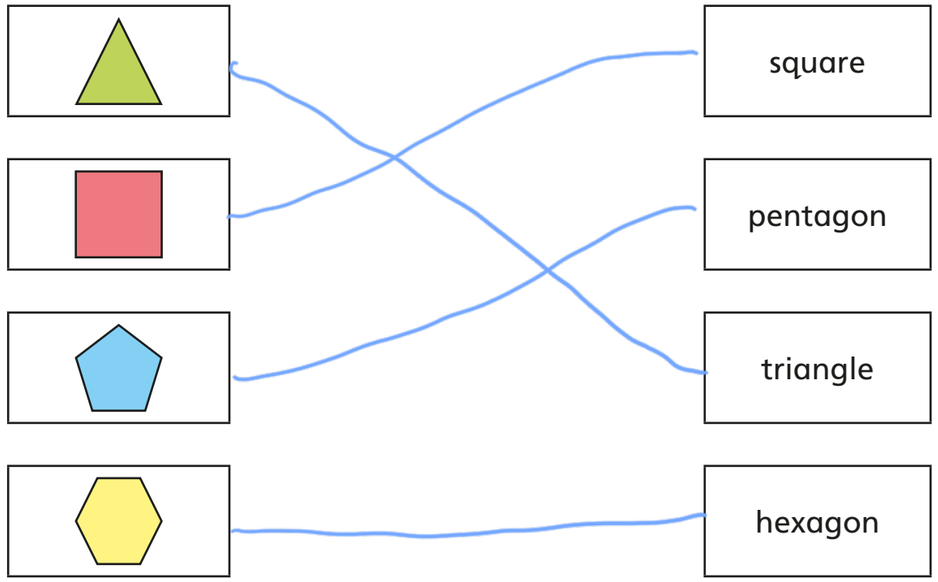

Match the shapes to the labels.

2 Use the words to label the shapes.

rectangle | hexagon | circle | triangle | pentagon

a) 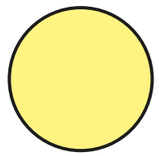

circle

c) 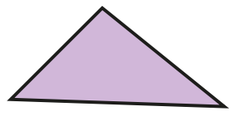

triangle

b) 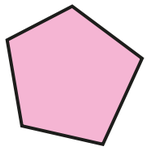

pentagon

d) 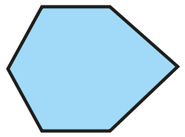

hexagon

3 Dora and Ron each have a shape.

a) 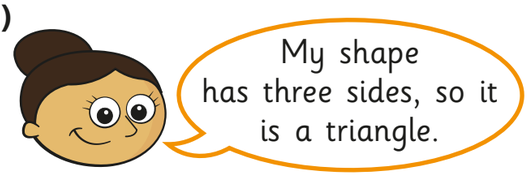

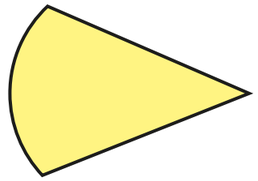

Why is Dora incorrect?

A triangle has three straight sides. This shape has two straight sides and one curved.

b) 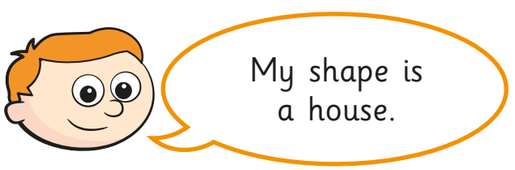

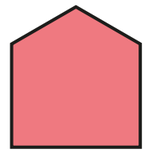

Why might Ron think that? Talk to a partner.

What is the mathematical name for Ron's shape?

pentagon

4 Here are some shapes.

a)

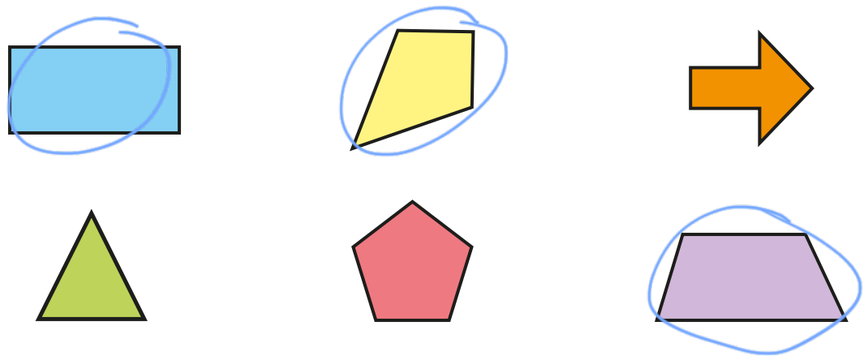

Circle all the quadrilaterals.

© White Rose Maths 2020

b)

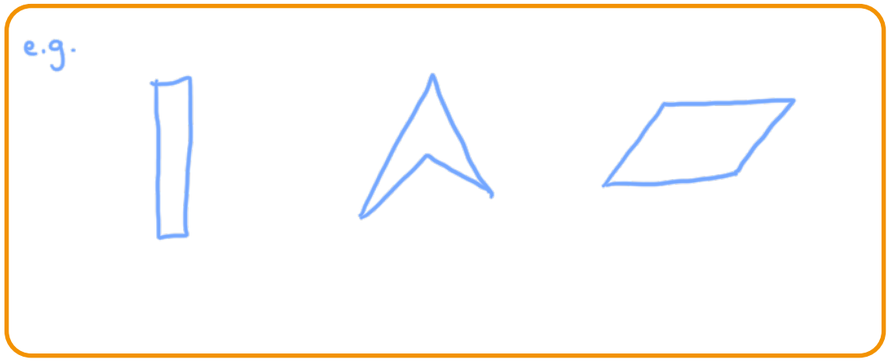

Draw three more quadrilaterals.

What do you notice about all the shapes you have drawn?

c)

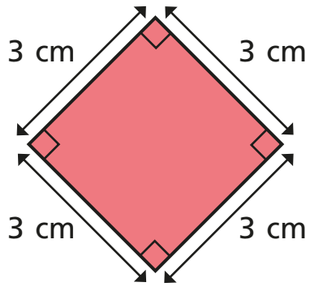

Is this shape a square?

Circle your answer. **yes** **no**

Compare answers with a partner.

5

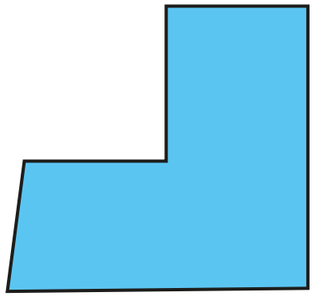

This shape is a hexagon.

Why is it a hexagon?

It has 6 sides.

6 What is the name of each shape?

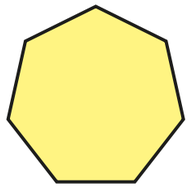

heptagon

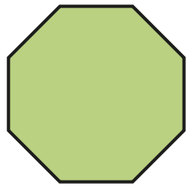

octagon

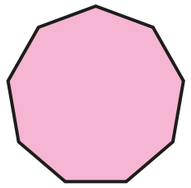

nonagon

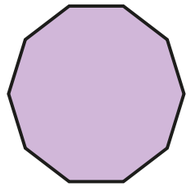

decagon

How do you know? Talk about it with a partner.

7

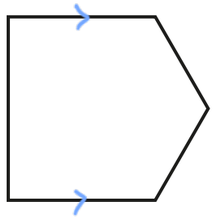

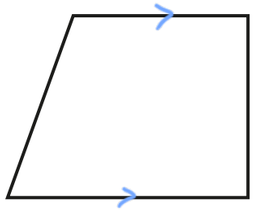

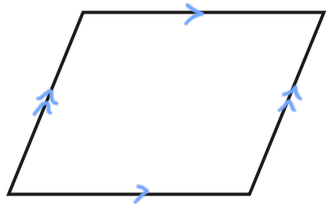

Each shape has at least one pair of parallel sides.

Draw on the shapes to show the parallel sides.

© White Rose Maths 2020

01. 07. 2020

Recognise and describe 3D shapes

1

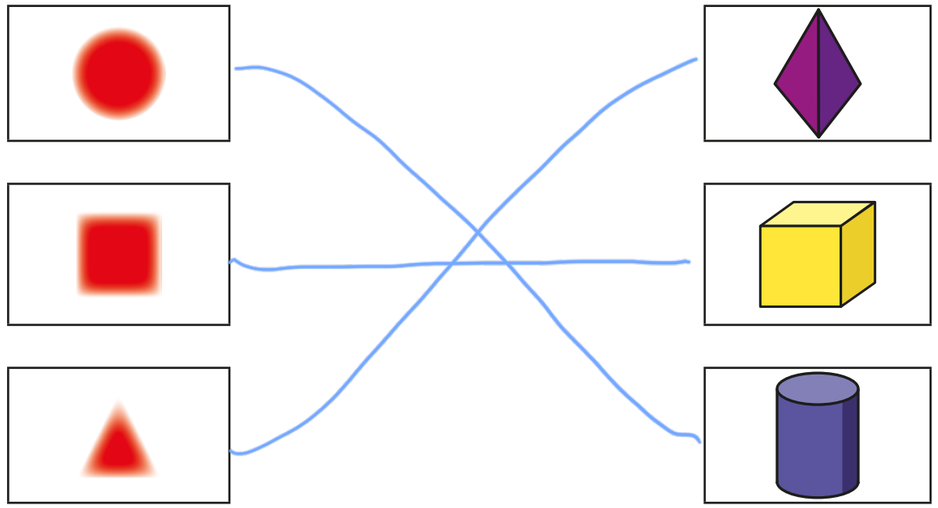

Kim paints the faces of some 3D shapes.

She stamps the faces on to a sheet of paper.

Match the stamp to the 3D shape.

2

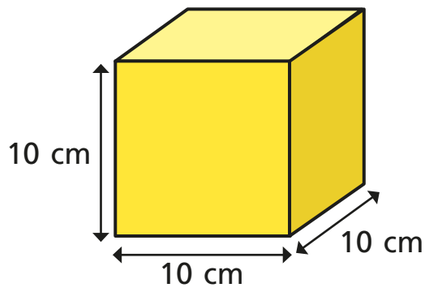

A cube is a special type of cuboid.

What is special about each face of a cube?

Talk about it with a partner.

3

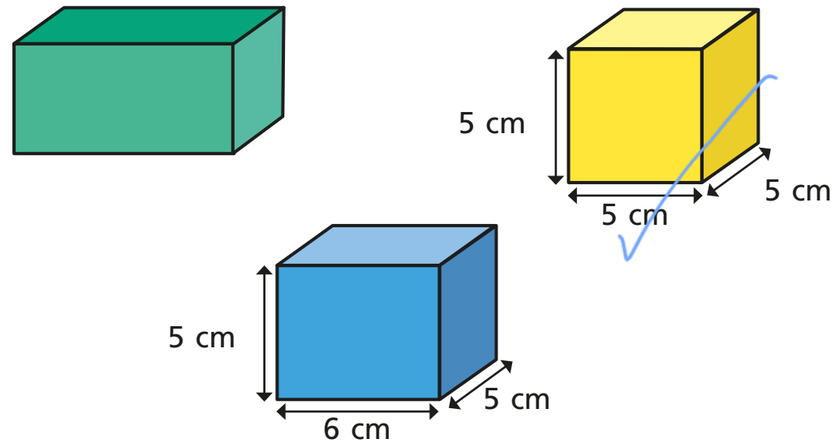

Which of the shapes is a cube? Tick your answer.

4

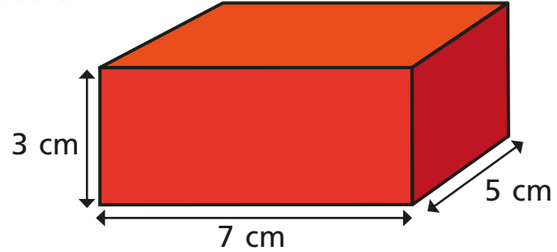

Here is a cuboid.

What do you notice about the opposite faces of a cuboid?

They are identical.

5

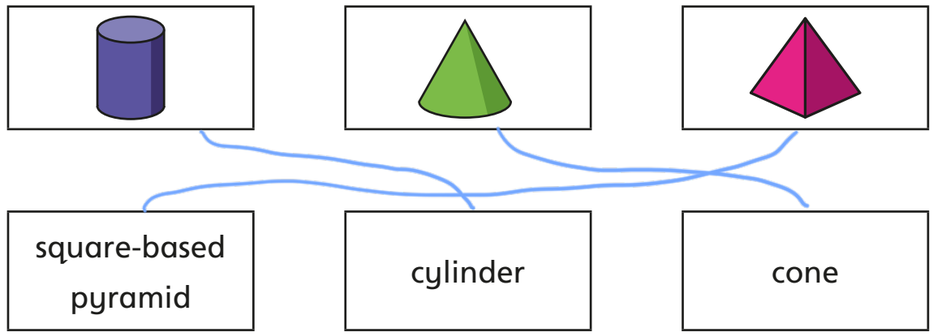

Match the 3D shapes to the labels.

© White Rose Maths 2020

6

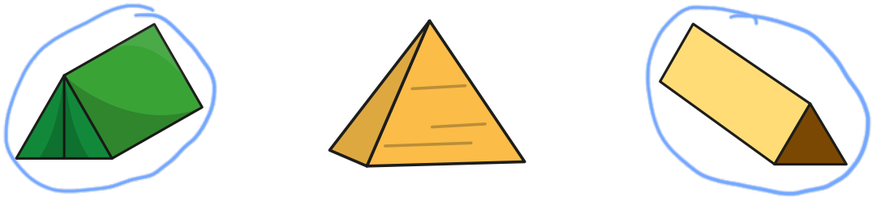

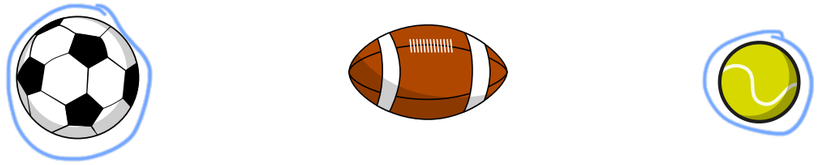

Here are some shapes.

a) Circle all the triangular prisms.

b) Circle all the spheres.

7 Complete the table.

Shape	Number of edges	Number of faces	Number of vertices
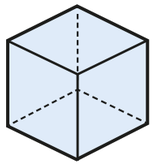	12	6	8
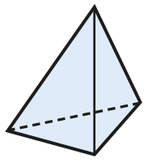	6	4	4
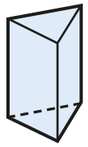	9	5	6

8

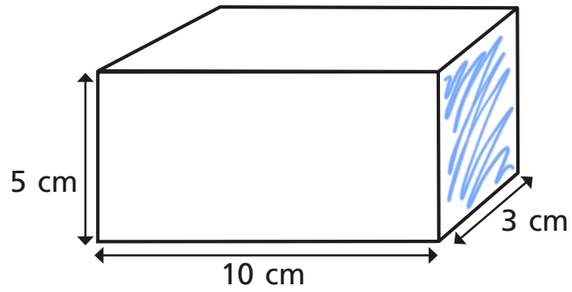

Here is a cuboid.

a) Shade a face that is a 5 cm by 3 cm rectangle.

b) What are the measurements of one of the other faces?

e.g. 10 cm by 5 cm

9 Huan sorts some shapes into prisms and non-prisms.

Prisms

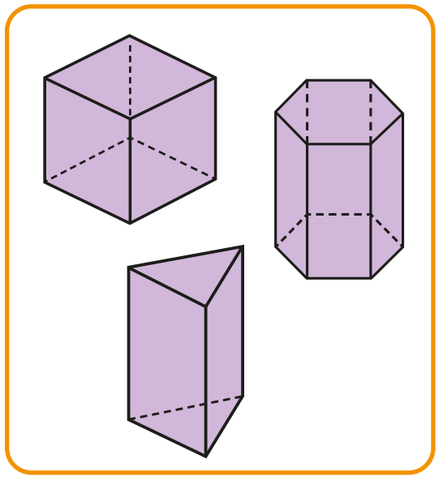

Non-prisms

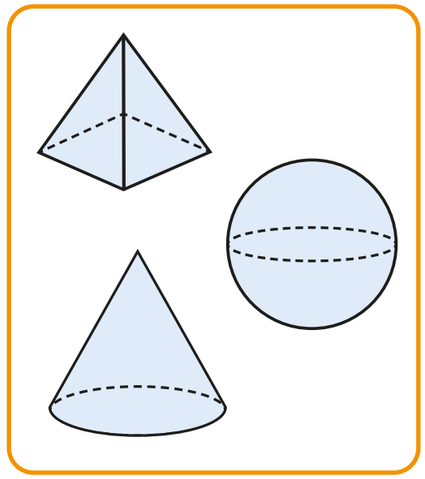

Talk to a partner about what a prism is like.

Can you find any prisms and non-prisms in your classroom?

© White Rose Maths 2020

02. 07. 2020

Telling the time to 5 minutes

1

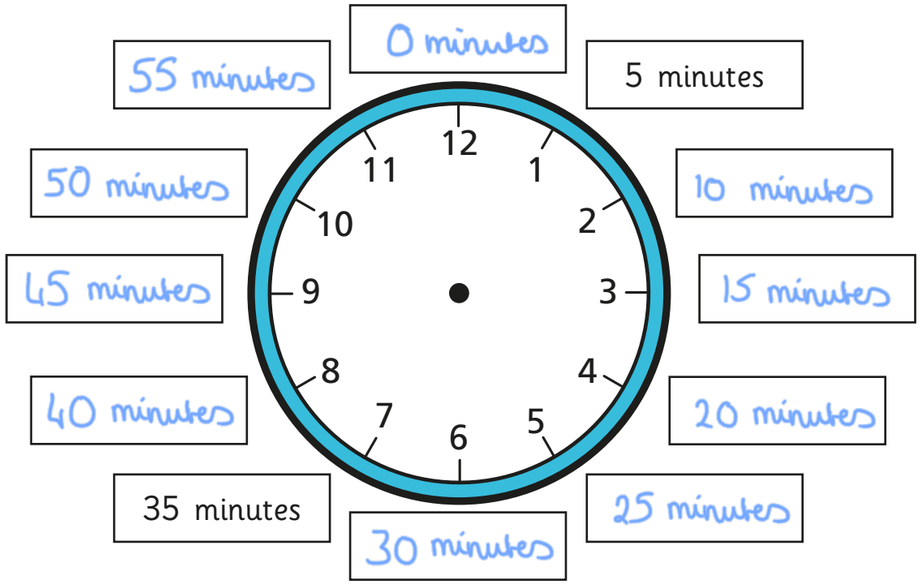

Label the clock to show the number of minutes past the hour.

2

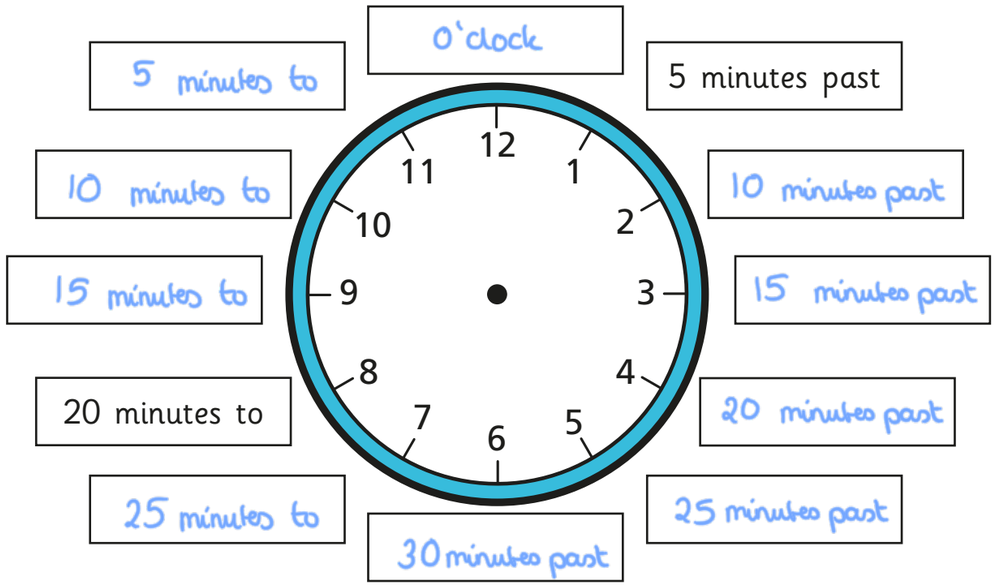

Label the clock to show what time would be shown if the minute hand was pointing to each interval.

Is there more than one possible answer for each label?

3

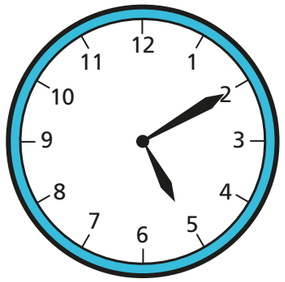

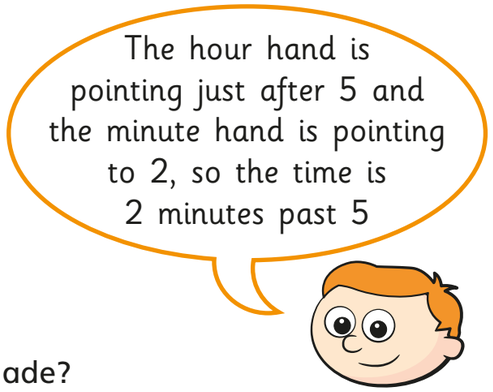

What mistake has Ron made?

The minute hand pointing to 2 means it is 10 minutes past not 2 minutes past.

What time is it? 10 minutes past 5

4 What time is shown on each clock?

a)

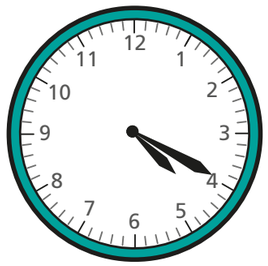

20 minutes past 4

c)

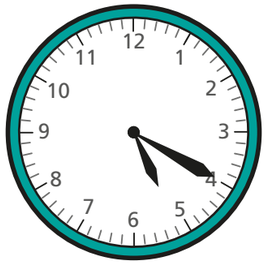

20 minutes past 5

b)

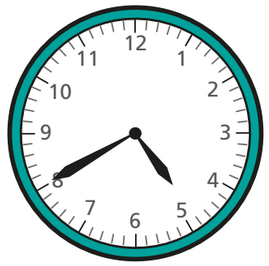

20 minutes to 5

d)

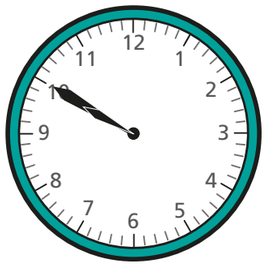

10 minutes to 10

© White Rose Maths 2020

5 Draw the hands on the clocks to show the correct times.

a)

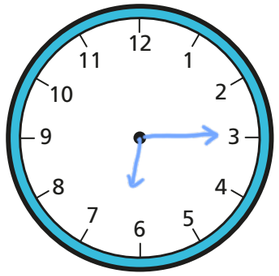

15 minutes past 6

c)

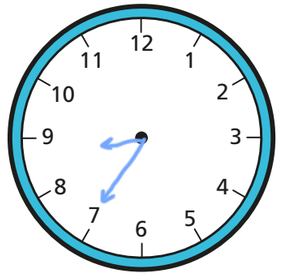

25 minutes to 9

b)

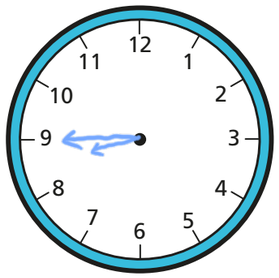

15 minutes to 9

d)

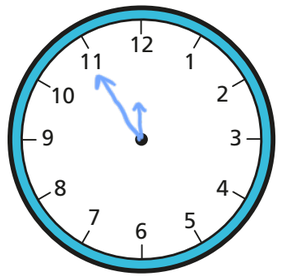

5 minutes to 12

6 Jack wants to tell the time, but the hour hand has fallen off the clock.

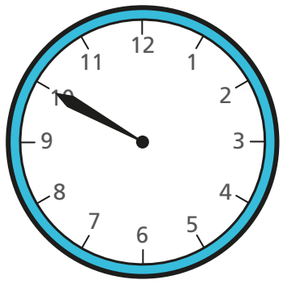

There are 12 different possible times it could be during a full day.

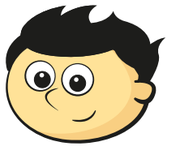

Do you agree with Jack? No

Talk about it with a partner.

7 The minute hand and the hour hand of a clock are both pointing to an even number.

It is before midday. What times could it be?

Give three possible answers.

e.g. 6 o'clock 8 o'clock 10 o'clock

Compare answers with a partner. Can you find any more?

8 The numbers of the clock face were written in Roman numerals but they have been rubbed off.

The current time has a V in the hour and a V in the minutes.

e.g.

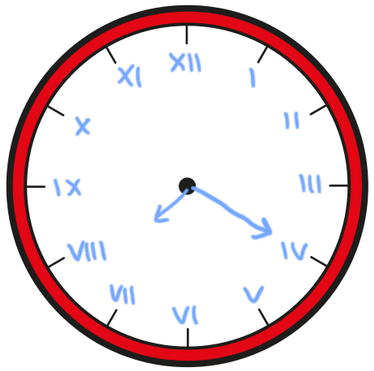

What time could it be? Draw your answer on the clock.

Are there any other answers?

various answers

Talk about it with a partner.

© White Rose Maths 2020