

**Monday 2nd November 2020**

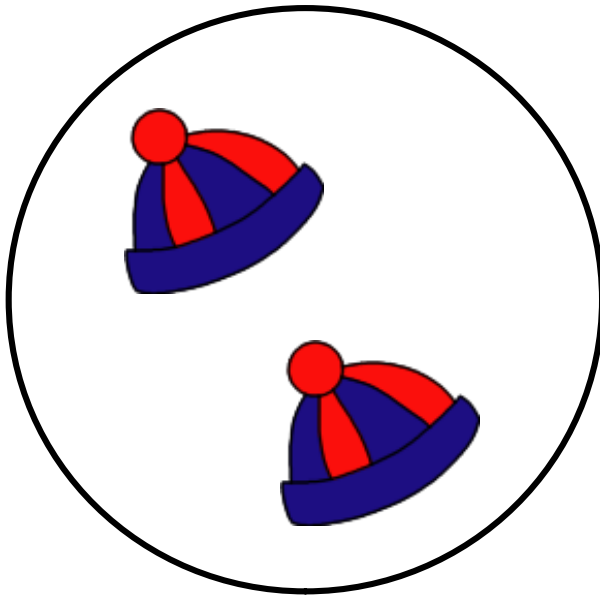

**Can you recognise how many are in a set?**



Watch Number Blocks episode  
one






**Tuesday 3rd November 2020**



**Can you recognise find one more than a number to 5?**








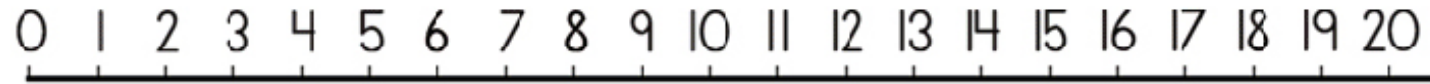







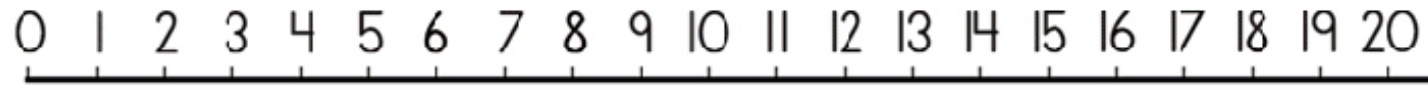




**Wednesday 5th November 2020**



**Can you find one less than 5?**











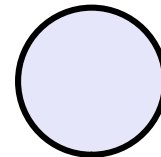



**Thursday 5th November 2020**

**Can you recognise a circle?**

**How many sides does it have?**

**Can you recognise a sphere?**

**How many faces does it have?**





**Friday 6th November 2020**

**Can you recognise a circle?**

**How many sides does it have?**

**Can you recognise a sphere?**

**How many faces does it have?**

